BERGVLIET HIGH SCHOOL

MATHEMATICS PAPER TWO

GRADE 11

DIAGRAM SHEETS

NAME:_____

MATHS TEACHER:_____

DIAGRAM SHEET 1

Question 2.1 and 2.2

DIAGRAM SHEET 2

Question 3.2

DIAGRAM SHEET 3

Question 5.1

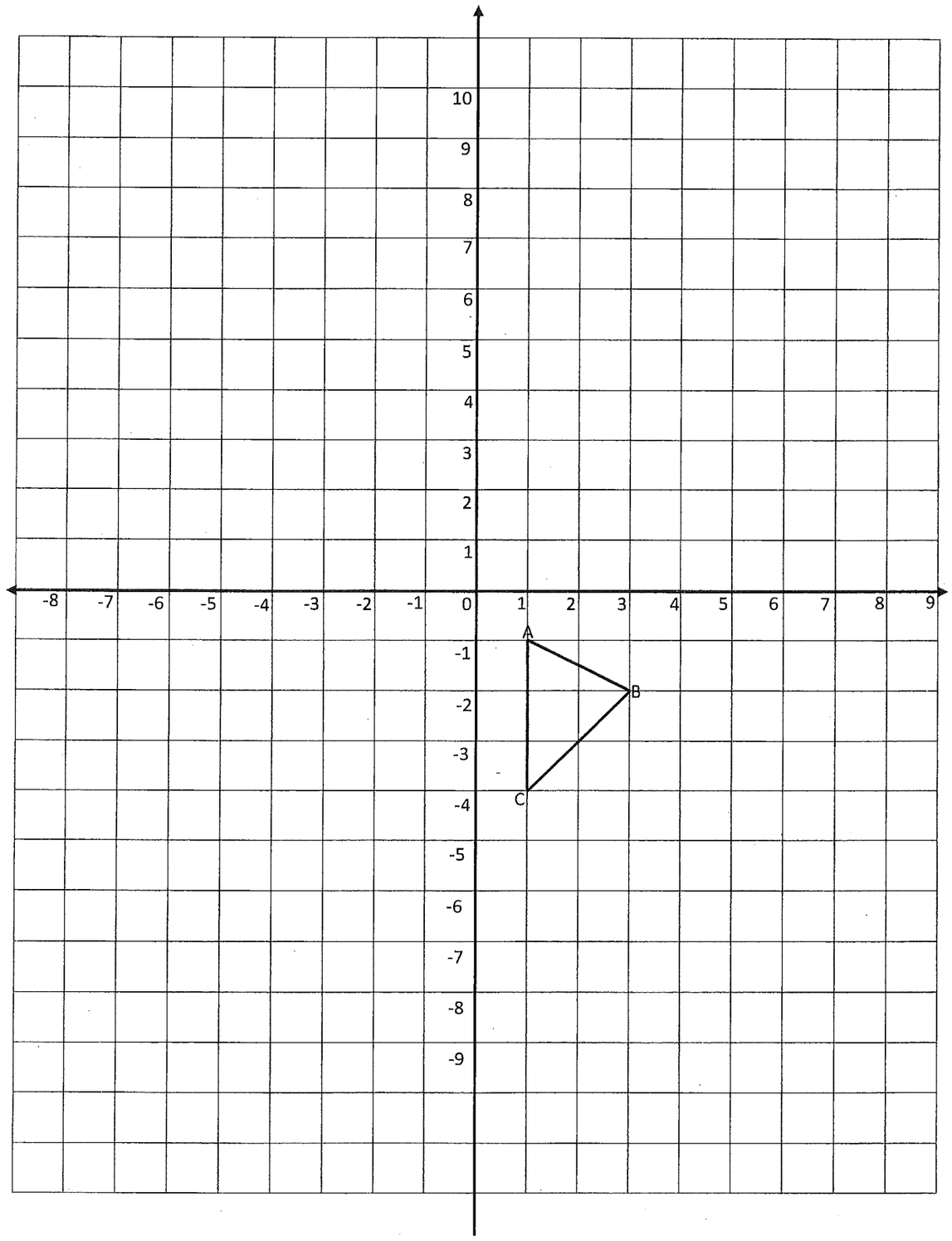

DIAGRAM SHEET 4

Question 9.2

HEIGHTS	$(x_i - \bar{x})$	$(x_i - \bar{x})^2$
72		
77		
75		
78		
76		
93		
64		
100		
62		
81		
69		
$\sum_{i=1}^{n}(x_i - \bar{x})^2 =$		